Jack's House

Blueprints

Name_____

Window 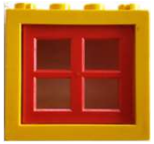

Door 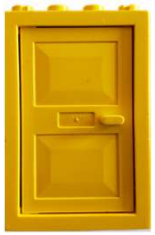

2x2 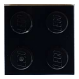

2x4 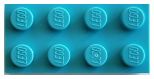

2x8 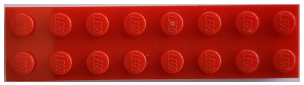

Roof 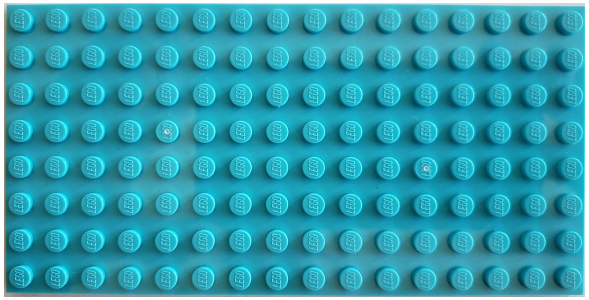

Floor 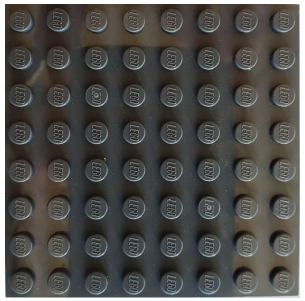

Jack's House

Material List

1

Name_____

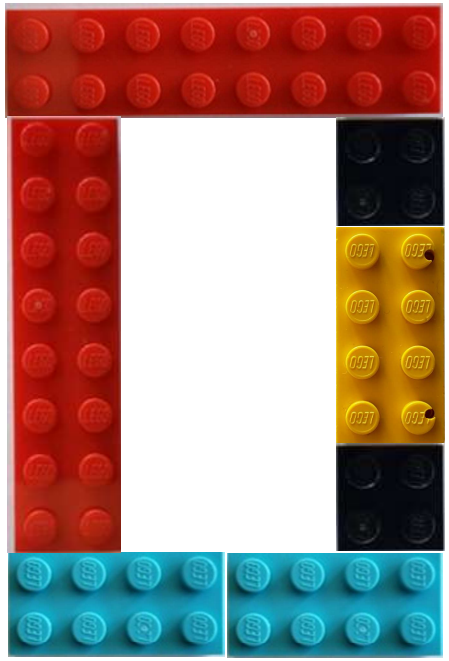

Wall B

Wall A

Wall C

Wall D

How many walls do we have? _____

Jack's House

Plan View

2

Name_____

Let's Measure Wall A

Top

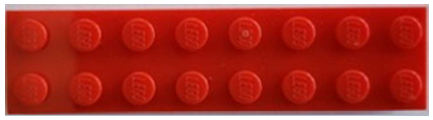

Side

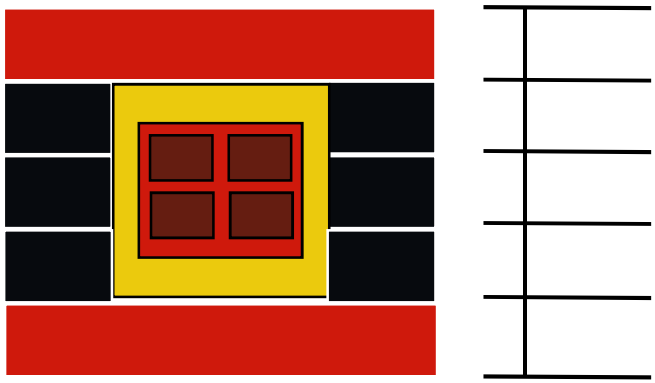

Let's count

How many black bricks do we need? 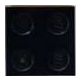	
How many red bricks do we need? 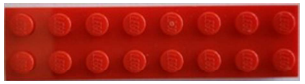	
How many windows do we need? 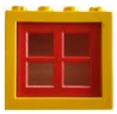	

Jack's House

Wall A
Elevation
3

Name_____

Let's Measure Wall B

Top

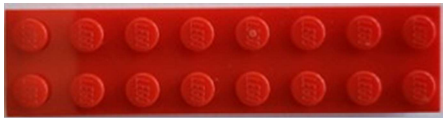

Side

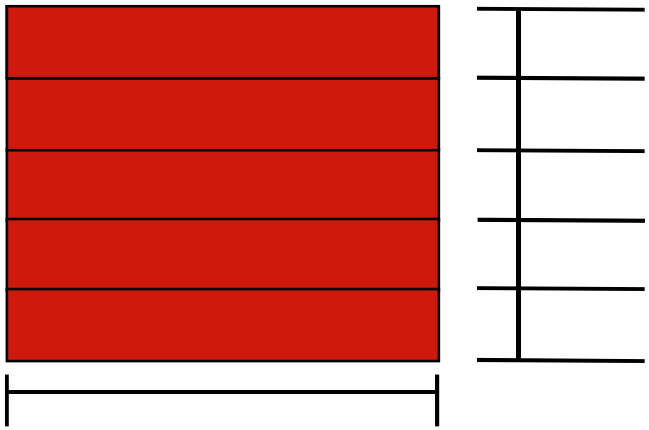

Let's Count!

How many red bricks do we need? 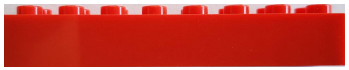	

Jack's House

Wall B
Elevation
4

Name_____

Let's Measure Wall C

Top

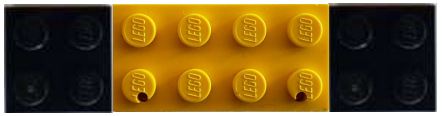

Side

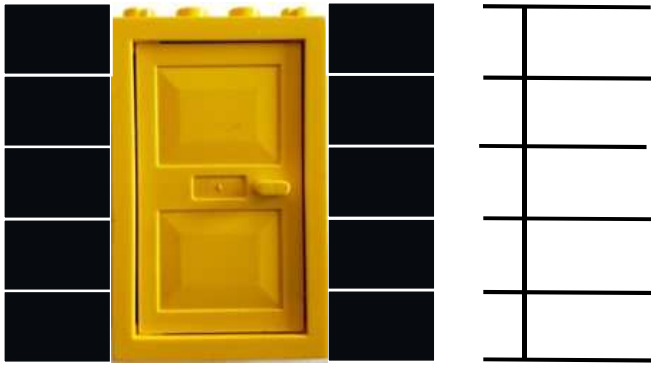

Let's Count!

How many black bricks do we need? 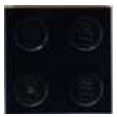	
How many doors do we need?? 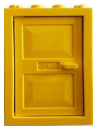	

Jack's House

Wall C
Elevation
5

Name_____

Let's Measure Wall D

Top

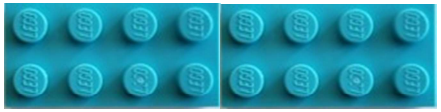

Side

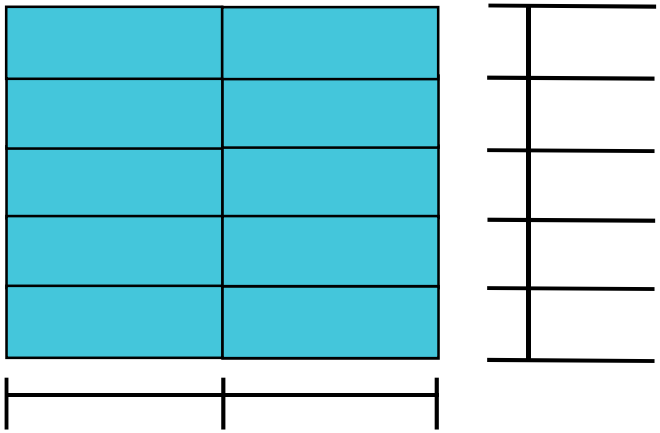

Let's Count!

How many blue bricks do we need? 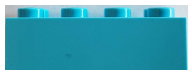	

Jack's House

Wall D
Elevation
6

Name_____

Roof and Floor

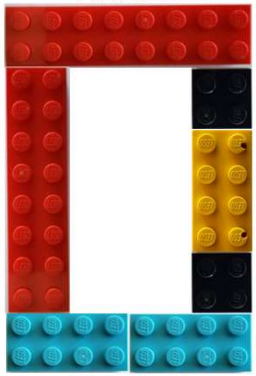

2 Floor

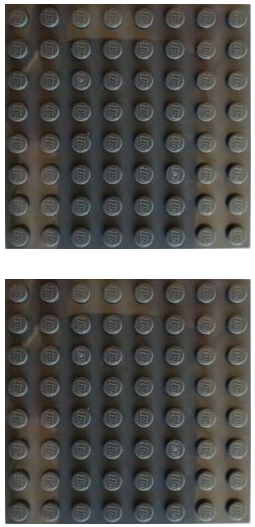

1 Roof

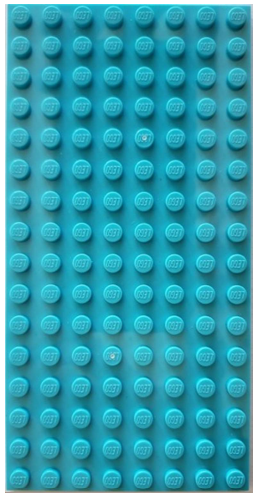

Jack's House

Roof and Floor

7